# MA 138 – Calculus 2 with Life Science Applications
# Nonlinear Autonomous Systems: Theory
(Section 11.3)

**Alberto Corso**
⟨alberto.corso@uky.edu⟩

Department of Mathematics
University of Kentucky

# Graphical Approach for $2 \times 2$ Systems

- We consider a system of two autonomous DEs of the form

$$\begin{cases} \dfrac{dx_1}{dt} &= f_1(x_1, x_2) \\ \dfrac{dx_2}{dt} &= f_2(x_1, x_2) \end{cases}$$

  i.e., we assume that the functions $f_i(\mathbf{x}) : \mathbb{R}^2 \longrightarrow \mathbb{R}$ do not explicitly depend on $t$.

- Using vector notation, we can write the system as $\dfrac{d\mathbf{x}}{dt} = \mathbf{f}(\mathbf{x})$ where $\mathbf{x} = \mathbf{x}(t) = (x_1(t), x_2(t))$ and $\mathbf{f}(\mathbf{x}) = (f_1(\mathbf{x}), f_2(\mathbf{x}))$.
- The curves

$$f_1(x_1, x_2) = 0 \qquad f_2(x_1, x_2) = 0.$$

  are called **zero isoclines** or **null clines**, and they represent the points in the $x_1x_2$-plane where the growth rates of the respective quantities

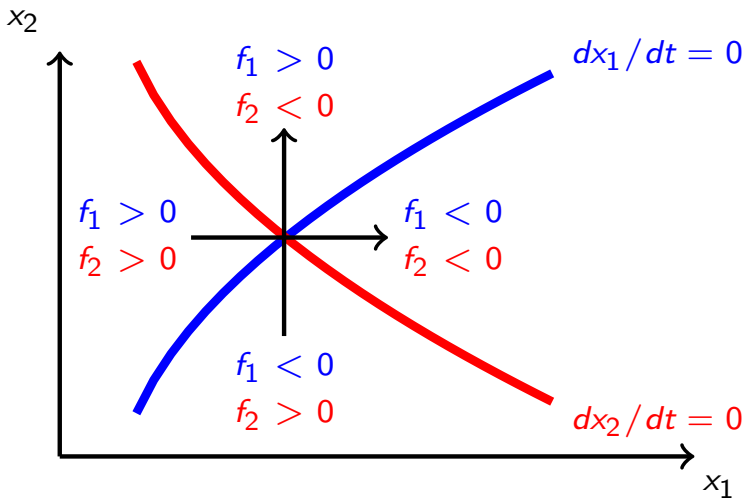

Let us assume that $x_1$ and $x_2$ are nonnegative; this restricts the discussion to the first quadrant of the $x_1x_2$-plane. The two curves in the picture on the right divide the first quadrant into four regions, and we label each region according to whether $dx_i/dt$ (that is, $f_i$) is positive or negative.

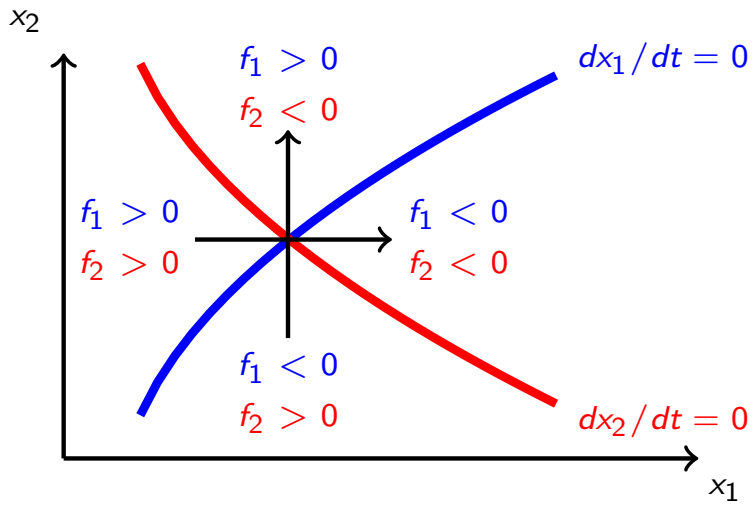

The point where both null clines in the picture intersect is a point equilibrium or critical point, which we call $\widehat{\mathbf{x}}$. We can use the graph to determine the signs of the entries in the Jacobi matrix

$$D\mathbf{f}(\widehat{\mathbf{x}}) = \begin{bmatrix} a_{11} & a_{12} \\ a_{21} & a_{22} \end{bmatrix} \qquad \text{where} \qquad a_{ij} = \frac{\partial f_i}{\partial x_j}(\widehat{\mathbf{x}}).$$

Clearly, the entry $a_{11}$ is the effect of a change in $f_1$ in the $x_1$-direction when we keep $x_2$ fixed. To determine the sign of $a_{11}$, follow the horizontal arrow in the picture: The arrow goes from a region where $f_1$ is positive to a region where $f_1$ is negative, implying that $f_1$ is decreasing and hence $a_{11} < 0$.

The signs of the other three entries are found similarly, and we obtain

$$D\mathbf{f}(\widehat{\mathbf{x}}) = \begin{bmatrix} - & + \\ - & - \end{bmatrix}.$$

Thus, the trace of $D\mathbf{f}(\widehat{\mathbf{x}})$ is negative and the determinant of $D\mathbf{f}(\widehat{\mathbf{x}})$ is positive.

We conclude that both eigenvalues have negative real parts and, therefore, that the equilibrium is locally stable.

## Example 1

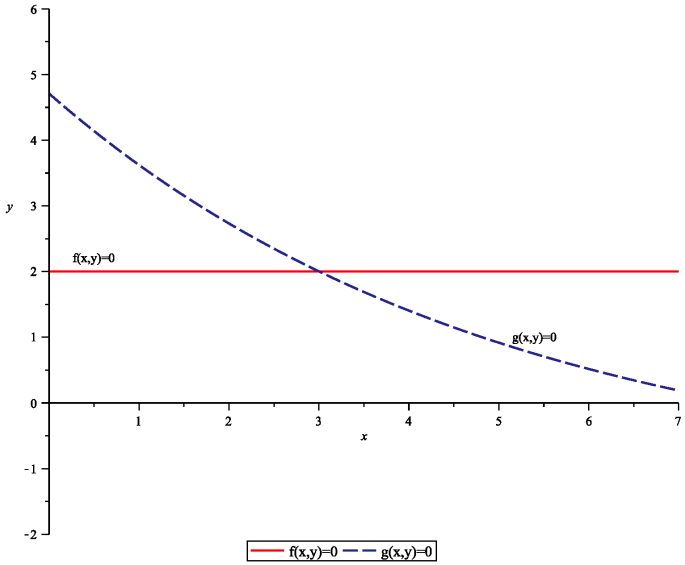

(Problem #9, Exam 4, Spring 2012)

Consider the system of autonomous DEs

$$\begin{cases} \dfrac{dx}{dt} = f(x,y) \\ \dfrac{dy}{dt} = g(x,y) \end{cases}$$

The zero isoclines (or nullclines) for this system of DEs are drawn in the picture on the side.

Assume that both functions $f$ and $g$ are positive in the region containing the origin and that $f$ and $g$ change sign when crossing their zero isoclines.

Use a graphical approach to find the sign structure of the Jacobi matrix at the equilibrium point $(3,2)$. Classify (if you can) the nature of the equilibrium point $(3,2)$. If not, say why.

## Example 2 (Example #4, Section 11.3, p. 695)

Use the graphical approach to analyze the equilibrium (3,2) of

$$\begin{cases} \dfrac{dx_1}{dt} &= 5 - x_1 - x_1x_2 + 2x_2 \\ \dfrac{dx_2}{dt} &= x_1x_2 - 3x_2 \end{cases}$$

# Remark

This simple graphical approach does not always give us the signs of the real parts of the eigenvalues, as illustrated in the following example: Suppose that we arrive at the Jacobi matrix in which the signs of the entries are

$$D\mathbf{f}(\widehat{\mathbf{x}}) = \begin{bmatrix} + & - \\ - & - \end{bmatrix}.$$

The trace may now be positive or negative. Therefore, we cannot conclude anything about the eigenvalues. In this case, we would have to compute the eigenvalues or the trace and the determinant explicitly and cannot rely on the signs alone.